COS 226	Algorithms and Data Structures	Fall 2009

Final

This test has 12 questions worth a total of 100 points. You have 180 minutes. The exam is closed book, except that you are allowed to use a one page cheatsheet (8.5-by-11, both sides, in your own handwriting). No calculators or other electronic devices are permitted. Give your answers and show your work in the space provided. **Write out and sign the Honor Code pledge before turning in the test.**

"I pledge my honor that I have not violated the Honor Code during this examination."

Problem	Score
0	
1	
2	
3	
4	
5	
Sub 1	

Problem	Score
6	
7	
8	
9	
10	
11	
Sub 2	

Total	

Name:

Login ID:

Precept:

P01	12:30	Anuradha
P02	3:30	Berk
P03	2:30	Corey

0. **Miscellaneous. (1 point)**

   Write your name and Princeton NetID in the space provided on the front of the exam, and circle your precept number.

1. **Analysis of algorithms. (15 points)**

   (a) Which of the following can be performed in *linear time* in the *worst case*?
   Write P (possible), I (impossible), or U (unknown).

   ___ Printing the keys in a binary search tree in ascending order.

   ___ Finding a minimum spanning tree in a weighted graph.

   ___ Finding all vertices reachable from a given source vertex in a graph.

   ___ Checking whether a digraph has a directed cycle.

   ___ Building the Knuth-Morris-Pratt DFA for a given string.

   ___ Sorting an array of strings, accessing the data solely via calls to `charAt()`.

   ___ Sorting an array of strings, accessing the data solely via calls to `compareTo()`.

   ___ Finding the closest pair of points among a set of points in the plane, accessing the data solely via calls to `distanceTo()`.

   (b) Match up each operation with the best description of its running time.

___ Insert into a red-black tree.	A. $\log N$ worst case
___ Insert into a 2d-tree.	B. $\log N$ amortized
___ Insert into a binary heap.	C. $\log N$ average case on random inputs

(c) The order-of-growth of the running time of one algorithm is N^2; the order-of-growth of the running time of a second algorithm is N^3. List two compelling reasons why a programmer would prefer to use the N^3 algorithm instead of the N^2 one.

-

-

(d) How many bytes does each `Node` object consume? Include all memory allocated by a call to `new Node(x, y, z)`. As usual, assume the following values for memory in Java: `int` (4 bytes), `double` (8 bytes), reference (4 bytes), object overhead (8 bytes).

```
public class Node {
    private Node left, right;
    private int count;
    private Point3D point;

    public Node(double x, double y, double z) {
        left  = null;
        right = null;
        count = 0;
        point = new Point3D(x, y, z);
    }
    ...
}

public class Point3D {
    private double x, y, z;
    public Point3D(double x, double y, double z) {
        this.x = x;
        this.y = y;
        this.z = z;
    }
    ...
}
```

2. **Breadth-first search. (8 points)**

(a)

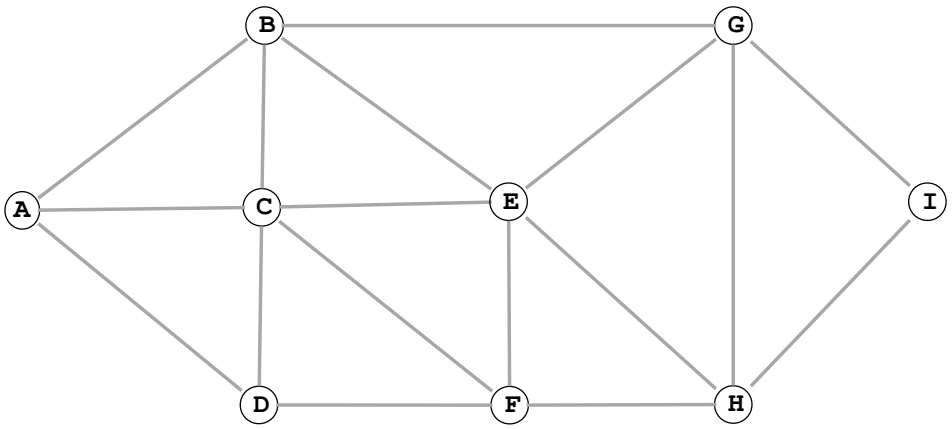

Run *breadth-first search* on the graph below, starting at vertex A. As usual, assume the adjacency sets are in sorted order, e.g., when exploring vertex F, the algorithm considers the edge F-C before F-D, F-E, or F-H.

List the vertices in the order in which the vertices are enqueued on the FIFO queue.

A B ___ ___ ___ ___ ___ ___ ___

(b) Consider two vertices x and y that are simultaneously on the FIFO queue at some point during the execution of breadth-first search from s in an undirected graph. Which of the following are true?

I. The number of edges on the shortest path between s and x is at most one more than the number of edges on the shortest path between s and y.

II. The number of edges on the shortest path between s and x is at least one less than the number of edges on the shortest path between s and y.

III. There is a path between x and y.

(a) I only.

(b) I and II only.

(c) I and III only.

(d) I, II and III.

(e) None.

3.

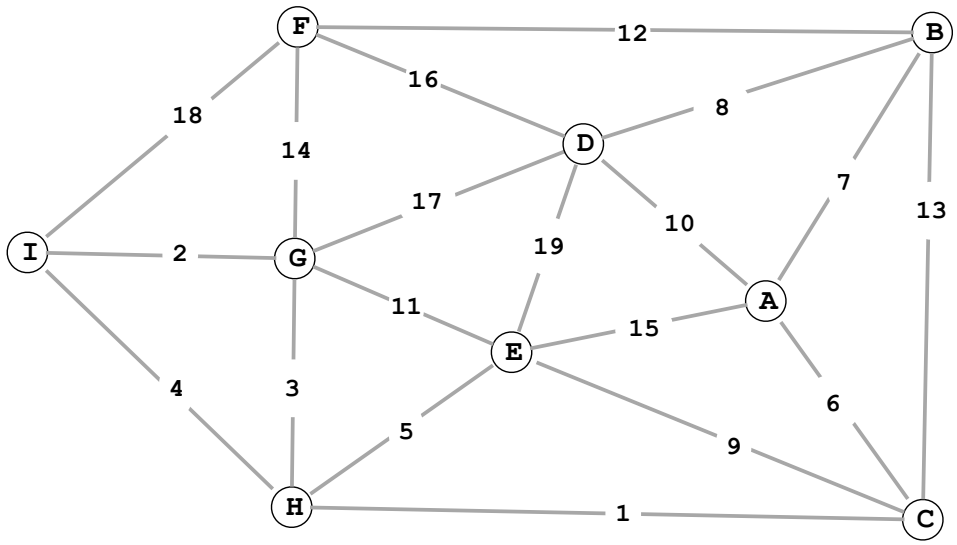

Minimum spanning tree. (10 points)

For parts (a), (b), and (c), consider the following weighted graph with 9 vertices and 19 edges. Note that the edge weights are distinct integers between 1 and 19.

(a) Complete the sequence of edges in the MST in the order that *Kruskal's algorithm* includes them.

1 ---- ---- ---- ---- ---- ---- ----

(b) Suppose that the edge *D-I* of weight w is added to the graph. For which values of w is the edge *D-I* in a MST?

The weighted graph from the previous page is repeated here for reference.

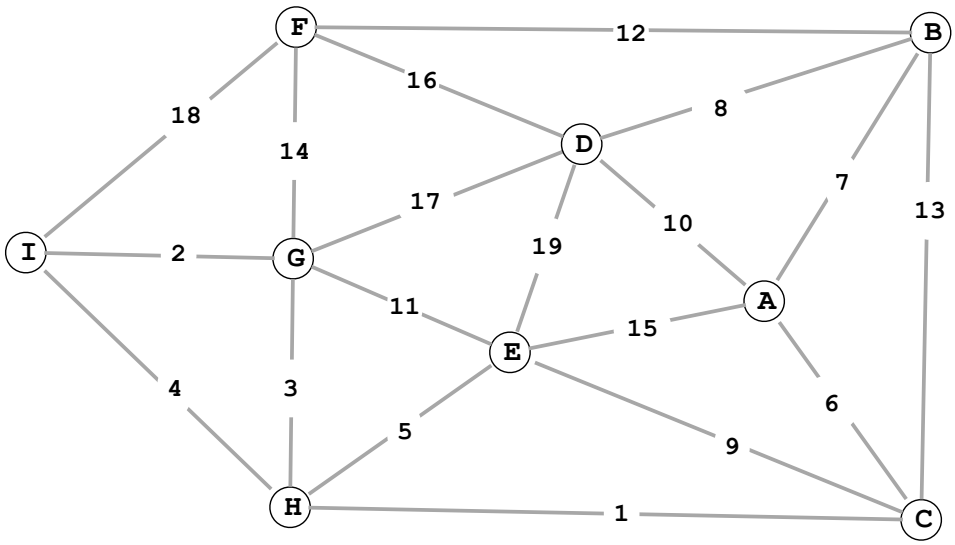

(c) Complete the sequence of edges in the MST in the order that *Prim's algorithm* includes them. Start Prim's algorithm from vertex A.

6 ---- ---- ---- ---- ---- ---- ----

(d) Given a minimum spanning tree T of a weighted graph G, describe an $O(V)$ algorithm for determining whether or not T remains a MST after an edge x-y of weight w is added.

4.

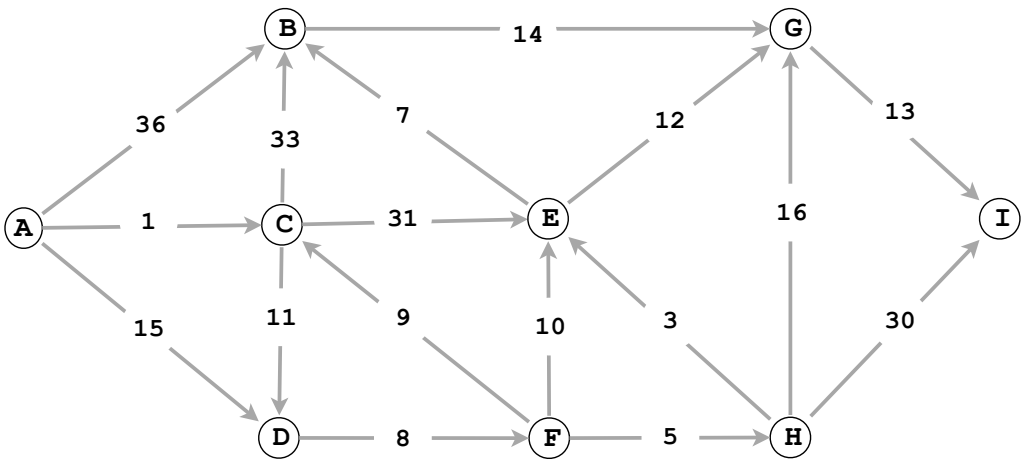

Shortest paths. (8 points)

Run *Dijkstra's algorithm* on the weighted digraph below, starting at vertex A.

(a) List the vertices in the order in which the vertices are dequeued (for the first time) from the priority queue and give the length of the shortest path from A.

vertex:	A	C	___	___	___	___	___	___	___
distance:	0	1	___	___	___	___	___	___	___

(b) Draw the edges in the shortest path tree with thick lines in the figure above.

5.

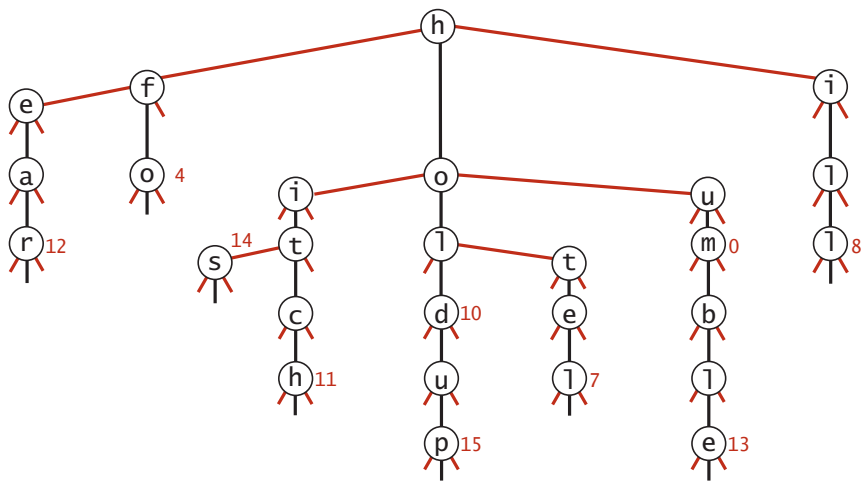

Ternary search tries. (8 points)

Below is the result of inserting a set of strings (and associated integer values) into a ternary search trie.

(a) List (in alphabetical order) the set of strings that were inserted.

(b) Add the string `hoho` (with associated value 77) and then add the string `horse` (with the associated value 88) to the TST and draw the results in the figure above.

(c) List two compelling reasons why a programmer would use a TST instead of a red-black tree.

-

-

6.

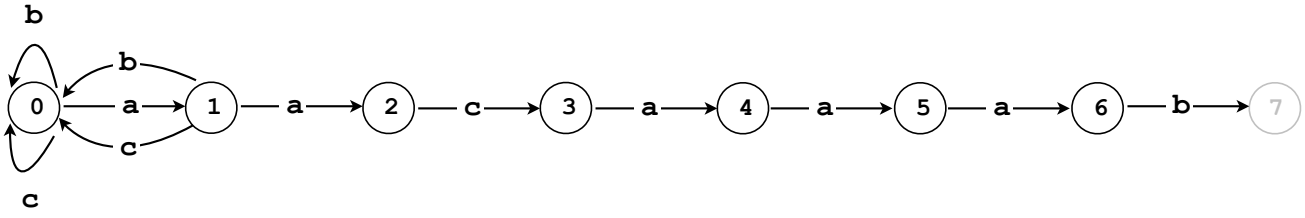

Substring search. (8 points)

Create the Knuth-Morris-Pratt DFA for the string `aacaaab` over the alphabet { `a, b, c` } by completing the following table. As usual, state 0 is the start state and state 7 is the accept state.

	0	1	2	3	4	5	6
a	1	2		4	5	6	
b	0	0					7
c	0	0	3				

You may use the following partially-completed graphical representation of the DFA for scratch work (but we will consider your solution to be the completed table above).

7.

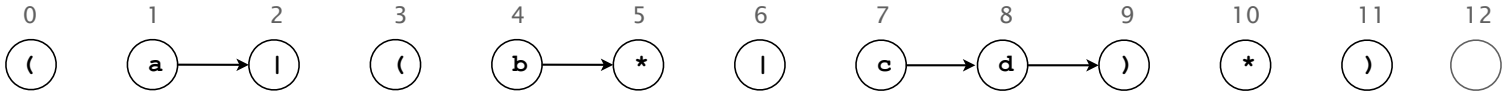

Regular expressions. (8 points)

Convert the regular expression `( a | ( b * | c d ) * )` into an equivalent NFA (nondeterministic finite state automaton) using the algorithm described in lecture by adding ϵ-transition edges to the diagram below.

8. **Burrows-Wheeler transform. (8 points)**

(a) What is the Burrows-Wheeler transform of

```
b  a  b  a  a  b  a  c
```

(b) What is the Burrows-Wheeler inverse transform of

```
7
b  b  b  b  a  a  a  a  a
```

9. **Circular suffixes. (6 points)**

Consider the following three Java code fragments for forming the circular suffixes of a string `s` of length `N`.

I.
```
s = s + s;
String[] circularSuffixes = new String[N];
for (int i = 0; i < N; i++)
   circularSuffixes[i] = s.substring(i, N+i);
```

II.
```
String[] circularSuffixes = new String[N];
for (int i = 0; i < N; i++)
   circularSuffixes[i] = s.substring(i, N) + s.substring(0, i);
```

III.
```
StringBuilder sb = new StringBuilder();
sb.append(s);
sb.append(s);
String[] circularSuffixes = new String[N];
for (int i = 0; i < N; i++)
   circularSuffixes[i] = sb.substring(i, N+i);
```

Which of the above code fragments consumes space proportional to N?

(a) I only.

(b) I and II only.

(c) I and III only.

(d) I, II and III.

(e) None.

10. **Tandem repeats. (10 points)**

A *tandem repeat* of a base string `b` within a string `s` is a substring of `s` consisting of at least one consecutive copy of the base string `b`. Given `b` and `s`, design an algorithm to find a tandem repeat of `b` within `s` of maximum length.

For example, if `s` is `"abcabcababcaba"` and `b` is `"abcab"`, then `"abcababcab"` is the tandem substring of maximum length (2 copies).

Your answer will be graded on correctness, efficiency, clarity, and succinctness. Let M denote the length of `b` and let N denote the length of `s`. For full credit, your algorithm should take time proportional to $M + N$.

(a) Describe your algorithm in the space below.

(b) What is the worst-case running time of your algorithm as a function of M and N? Circle the best answer.

N M $M + N$ MN N^2 M^2 other _____

11. **Reductions. (10 points)**

Consider the following two problems:

- 3SUM. Given N integers $x_1, x_2, \ldots, x_N$, are there three distinct indices i, j, and k such that $x_i + x_j + x_k = 0$?

- 4SUM. Given N integers $x_1, x_2, \ldots, x_N$, are there four distinct indices i, j, k, and l such that $x_i + x_j + x_k + x_l = 0$?

(a) Show that 3SUM linear-time reduces to 4SUM. To demonstrate your reduction, give the 4SUM instance that you would construct to solve the following 3SUM instance: $x_1, x_2, \ldots, x_N$.

(b) Suppose that Alice discovers an $N^{1.9}$ algorithm for 3SUM and Bob discovers an $N^{1.9}$ lower bound for 4SUM. Which of the following can you infer from the fact that 3SUM linear-time reduces to 4SUM?

I. There does not exist an $N^{1.8}$ algorithm for 3SUM.

II. 3SUM and 4SUM have the same asymptotic complexity.

III. There exists an $N^{1.9}$ algorithm for 4SUM.

(a) I only.

(b) I and II only.

(c) I and III only.

(d) I, II and III.

(e) None.